53A

Nom .....

Prénom .....

Date .....

Maths au CE1

Espace et Géométrie

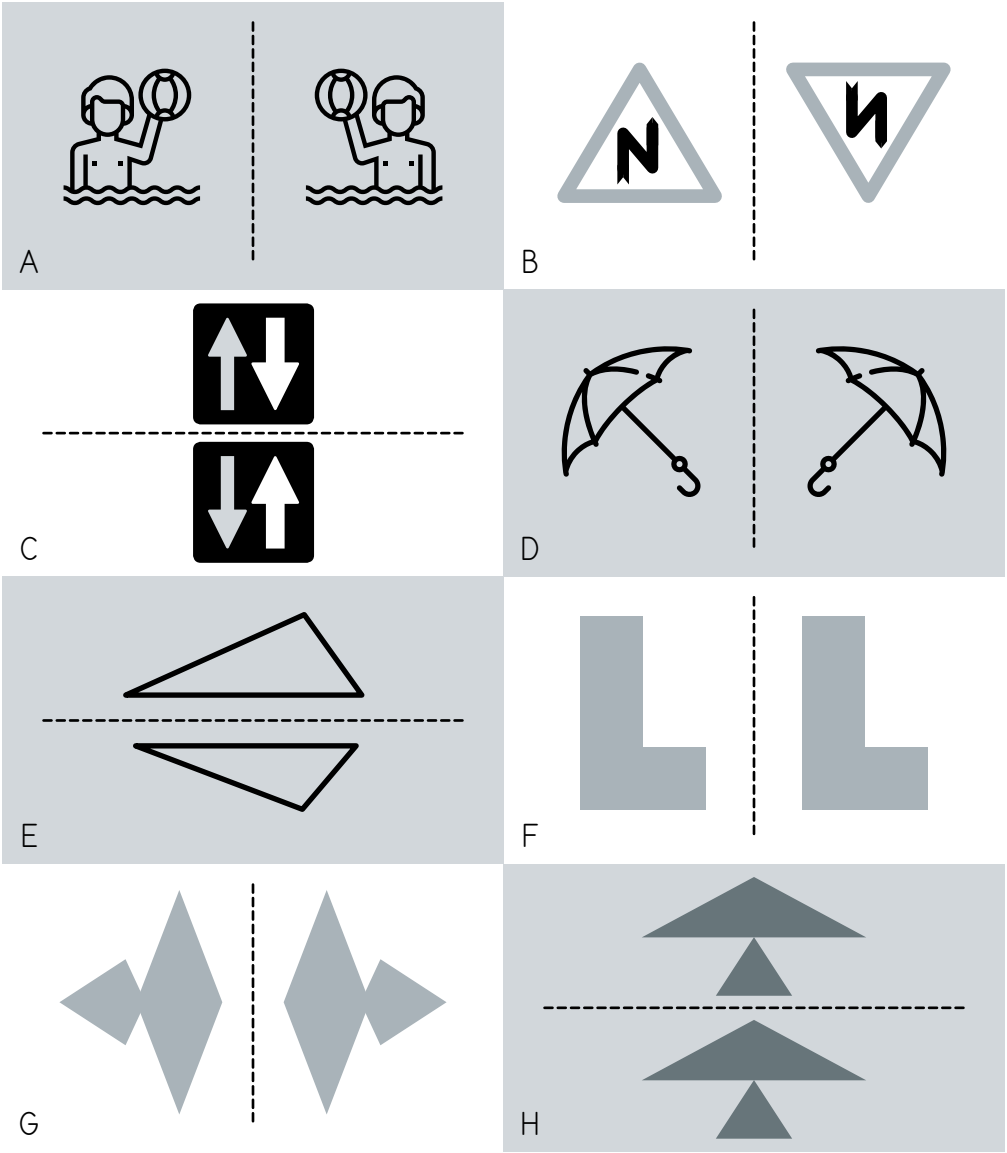

Observe les dessins qui se trouvent dans les cadres. Dans certains cadres, les deux figures sont symétriques par rapport au trait en pointillés.

Indique les lettres désignant ces cadres : .....

53A

Nom .....

Prénom .....

Date .....

Maths au CE1

Espace et Géométrie

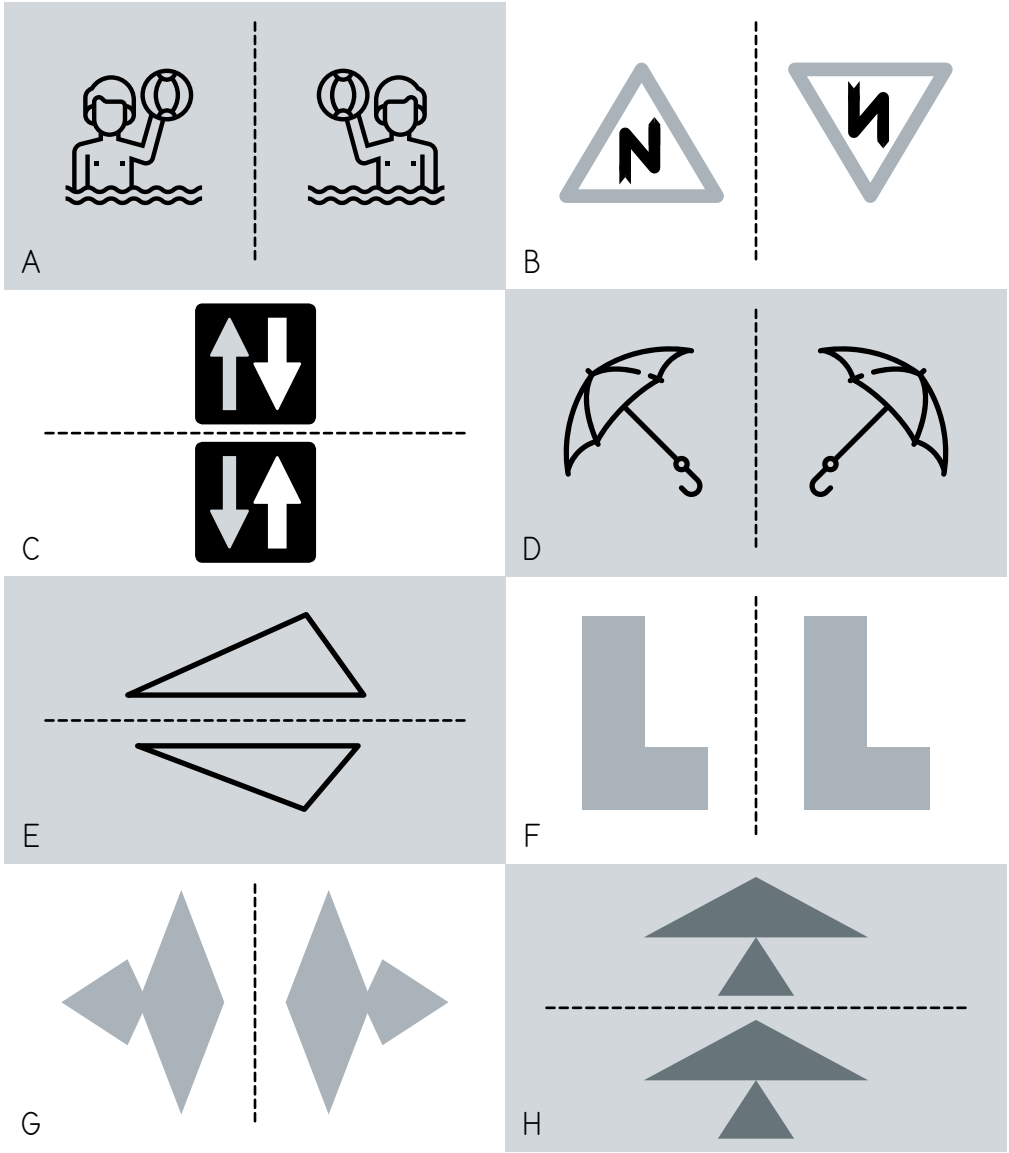

Observe les dessins qui se trouvent dans les cadres. Dans certains cadres, les deux figures sont symétriques par rapport au trait en pointillés.

Indique les lettres désignant ces cadres : .....